
















Zadanie 5






Ile palców jest razem?













 +  =  +  = 





 +  =  +  = 

 +  =  +  = 

 +  =  +  = 

 +  =  +  = 

 +  =  +  = 

 +  =  +  = 